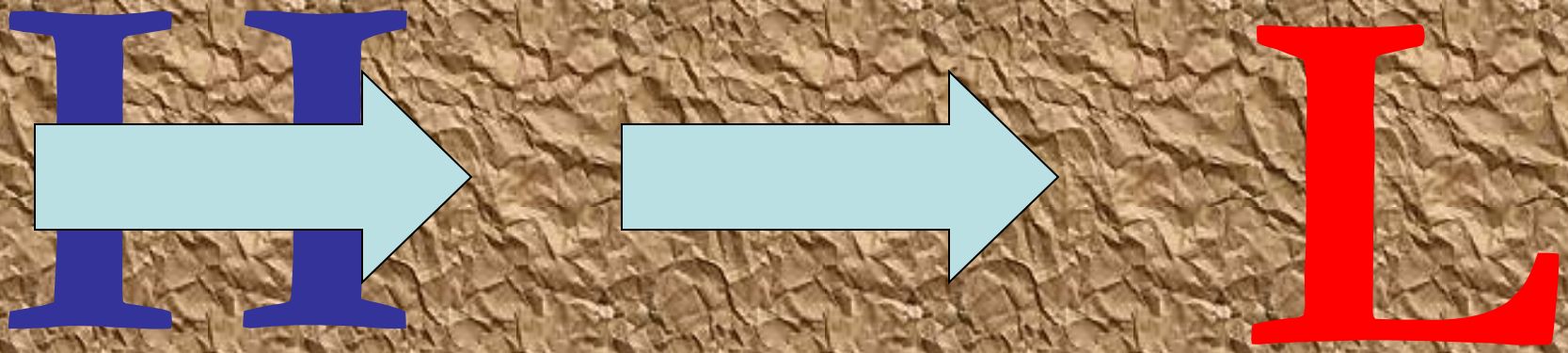

Wind moves from High to Low or Low to High Air Pressure?

BUT, will the wind have a straight path between High and Low?

Why or Why Not?

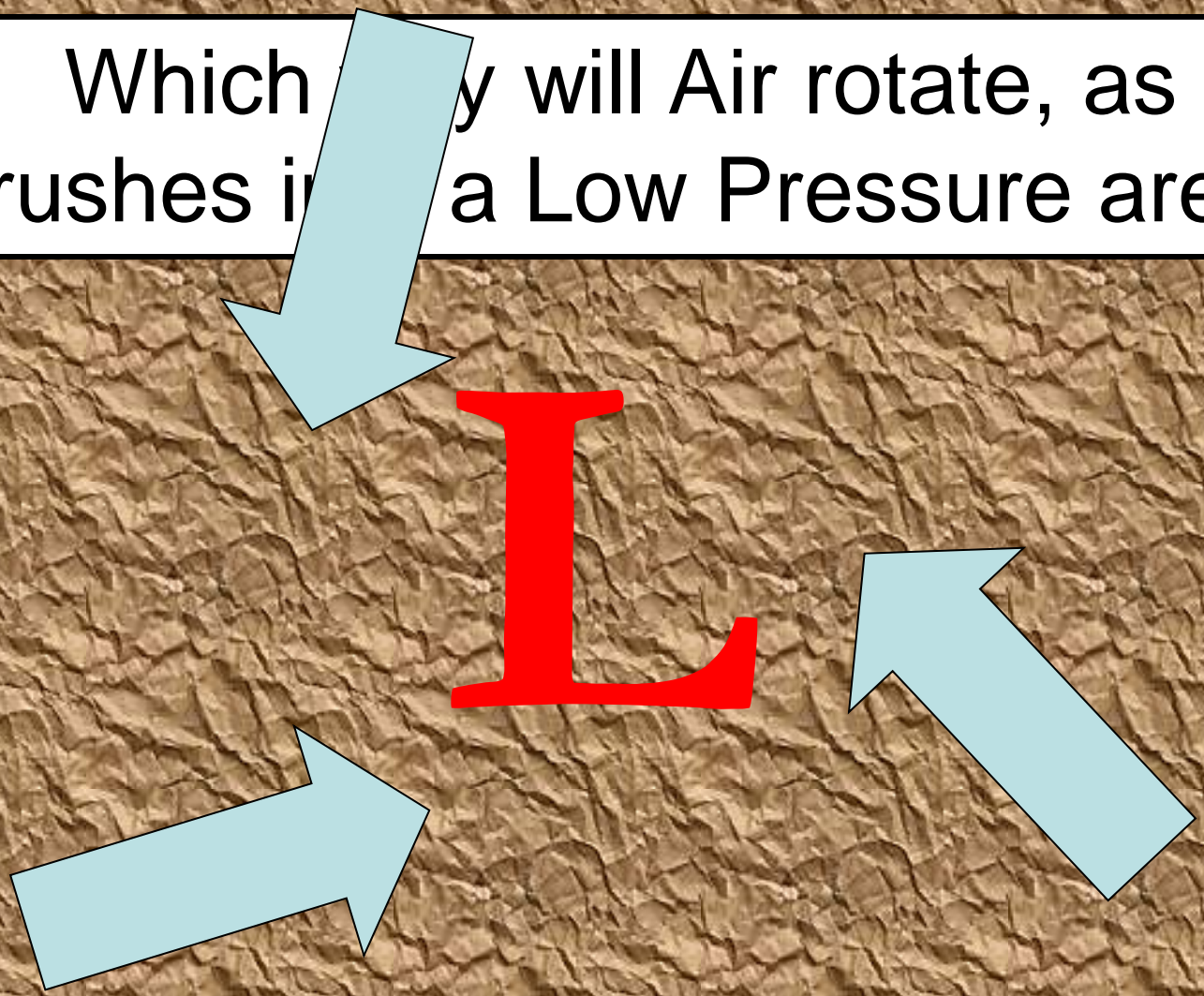

Which way will Air rotate, as it rushes in a Low Pressure area?

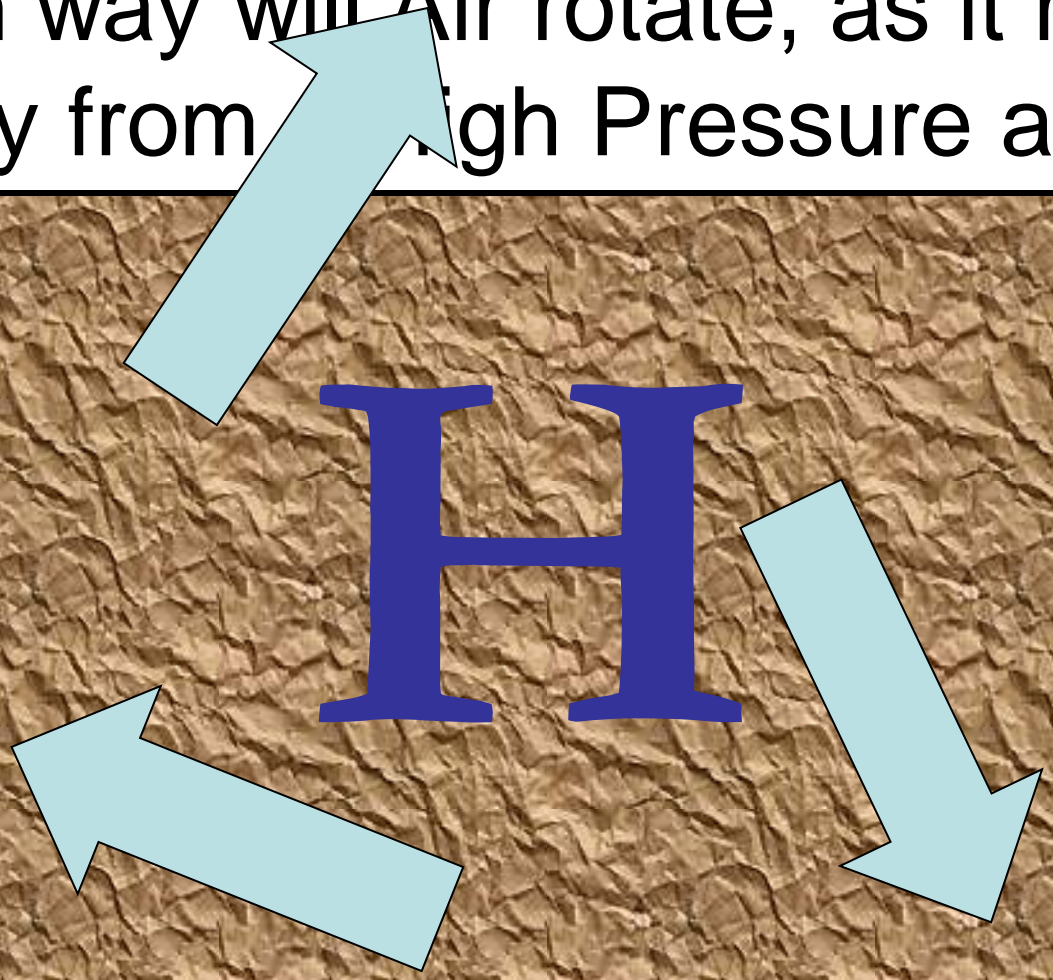

Which way will Air rotate, as it rushes away from High Pressure area?